Verdoppelungsaufgaben im Zehnerfeld (2)

1

1	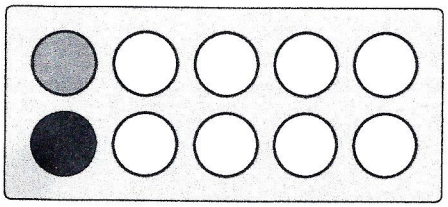	1 + 1	
2	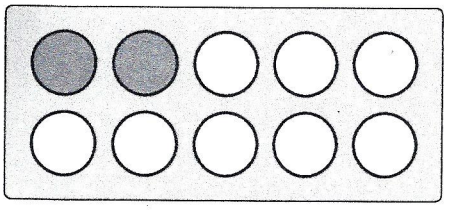	+	
3	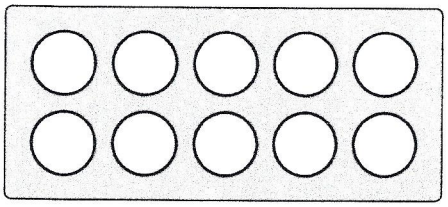	+	
4	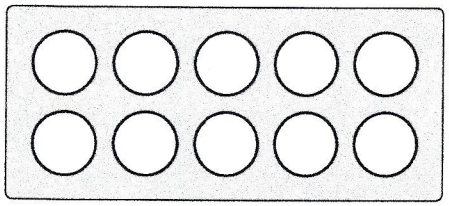	+	
5	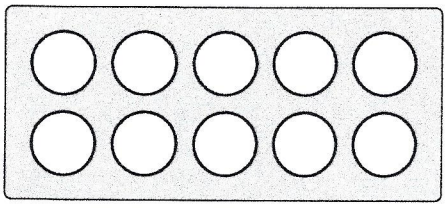	+	

2

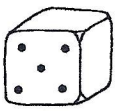 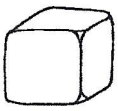

+ =

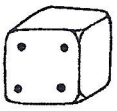 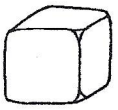

+ =

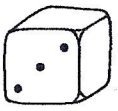 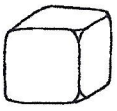

+ =

Ellen Kraft: Rechenstrategien im Zahlenraum bis 20 trainieren
© Persen Verlag

1. Verdoppelung im Zehnerfeld malen, Aufgabe und Ergebnis notieren
2. Würfelpunkte verdoppeln, Verdoppelungsaufgabe und Ergebnis notieren

99a2026ef8325fb9a7ded94bbb6bf6e3