Halbieren (1)

10 = ___ + ___

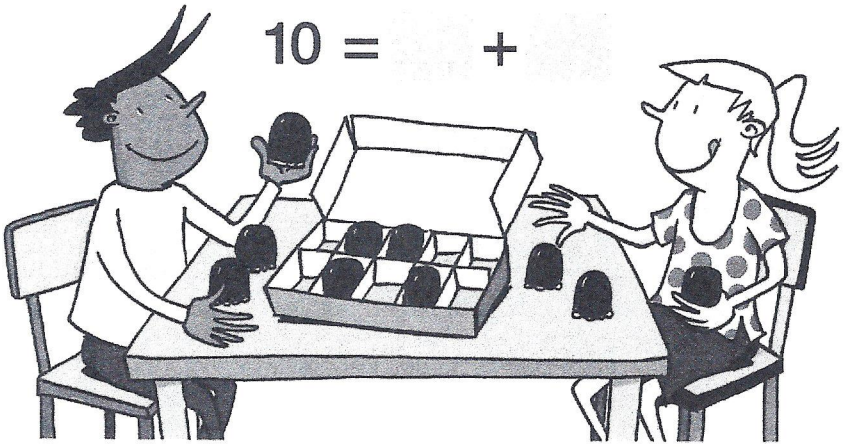

1

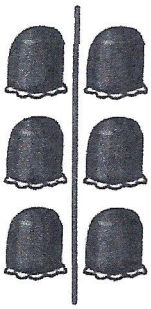

6 = 3 + ___

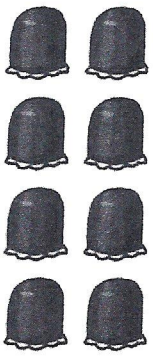

8 = 4 + ___

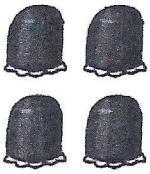

4 = 2 + ___

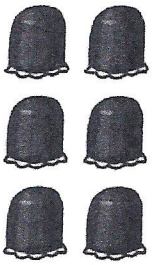

6 = 3 + ___

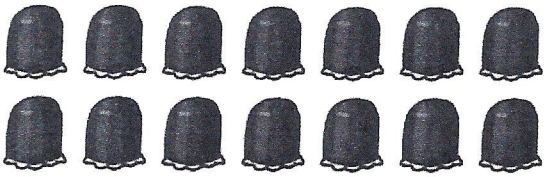

14 = ___ + ___

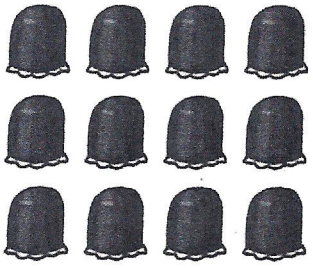

12 = ___ + ___

Ellen Kraft: Rechenstrategien im Zahlenraum bis 20 trainieren
© Persen Verlag